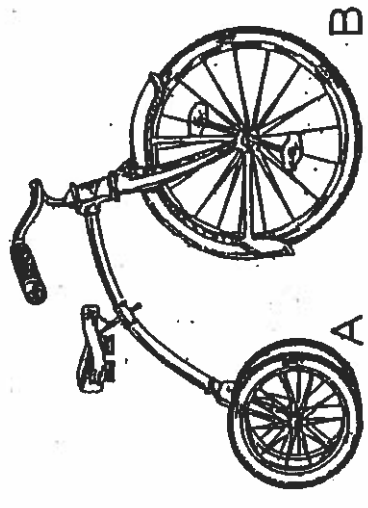

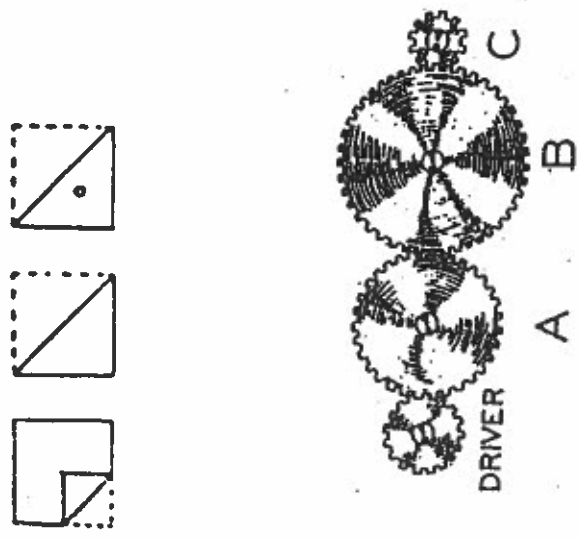


- 1) 50 43 49 44 48 45 A.46 B.47 C.44 D.42 E.43



Which wheel turns around more times in going a block?
(If equal, mark C)



Which gear will make the most turns in a minute?