1) 66 59 73 66 80

a) 73 b) 94 c) 72 d) 87 e) 71

2)

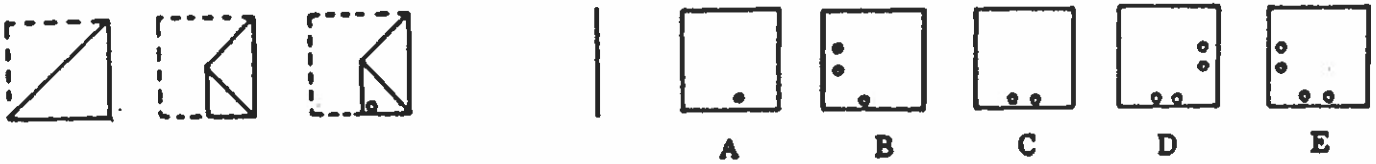


3)

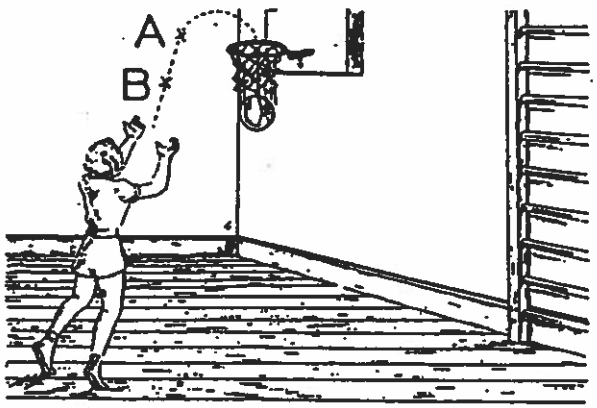


At which point was the ball going faster?
(If equal, mark C.)

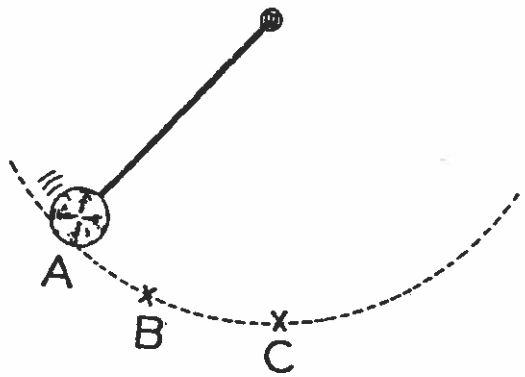


At which point will the pendulum be going fastest?